Number bonds to 10

1

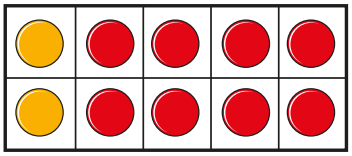

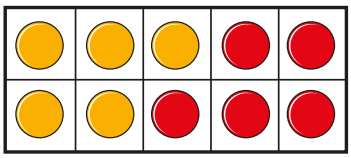

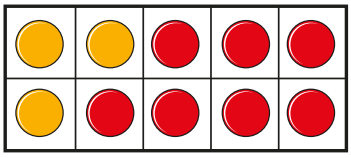

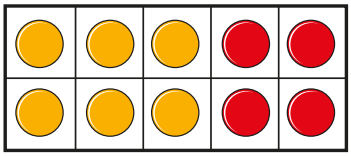

Match the ten frames to the number sentences.

3 + 7 = 10

6 + 4 = 10

2 + 8 = 10

5 + 5 = 10

2 Complete the bar models.

a)

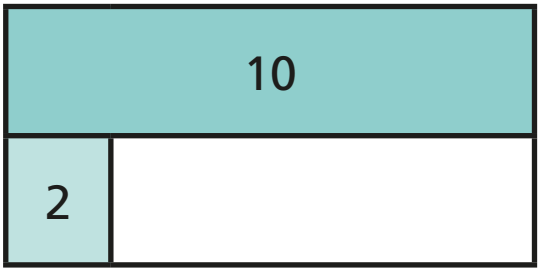

c)

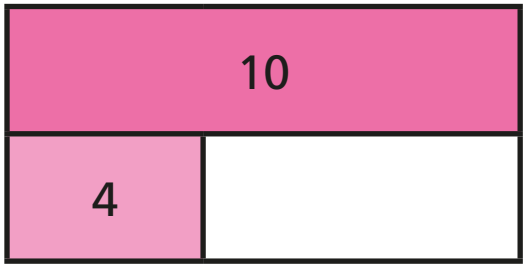

b)

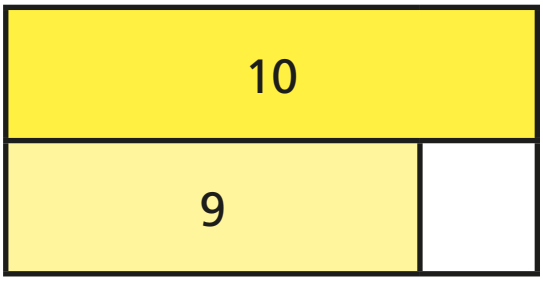

d)

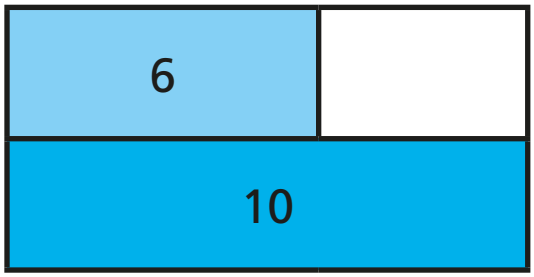

3

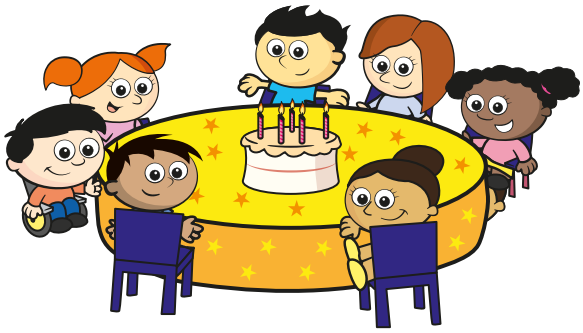

10 children can sit at this table.

How many more children can sit down?

☐ more children can sit down.

4 Sam and Mo have 10 sweets between them.

Sam has 4 sweets. 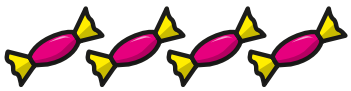

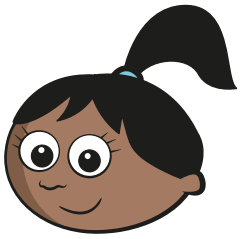

How many sweets does Mo have?

Mo has ☐ sweets.

5 Take 10 cubes.

Give some to your friend.

How many cubes could you each have?

© White Rose Maths 2019